# How Many Sides?

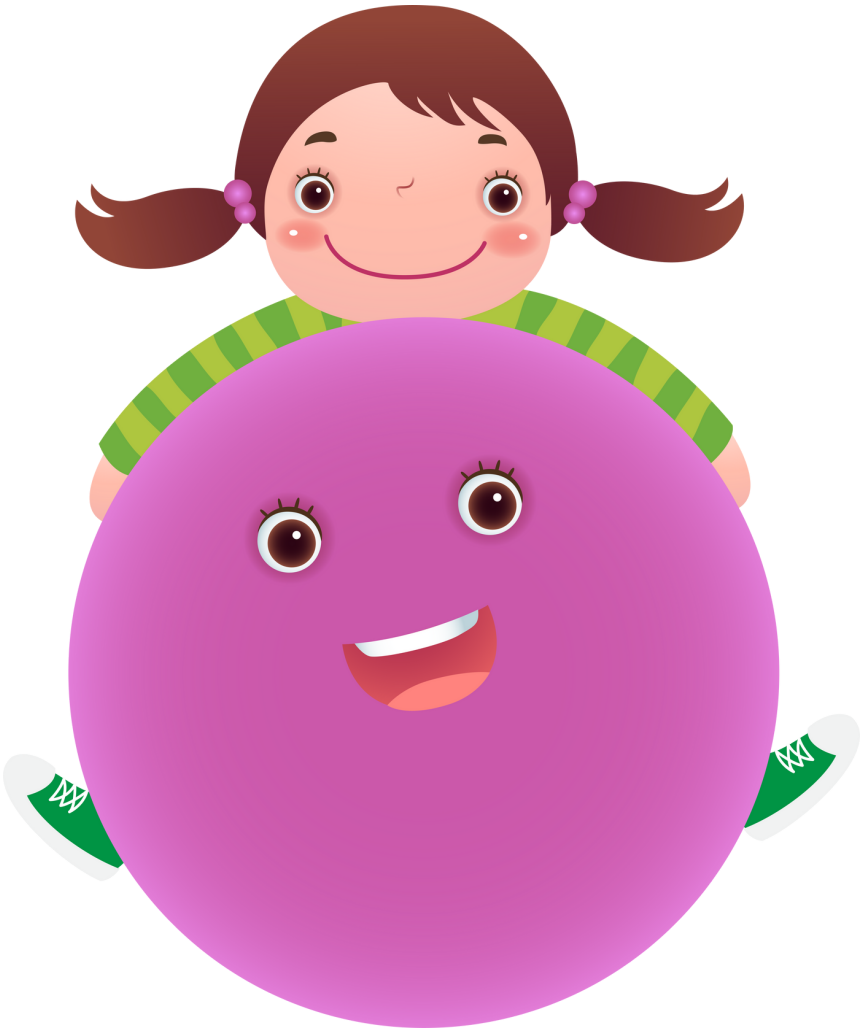

Circle the correct number of sides of each shapes.

1 0 2

# How Many Sides?

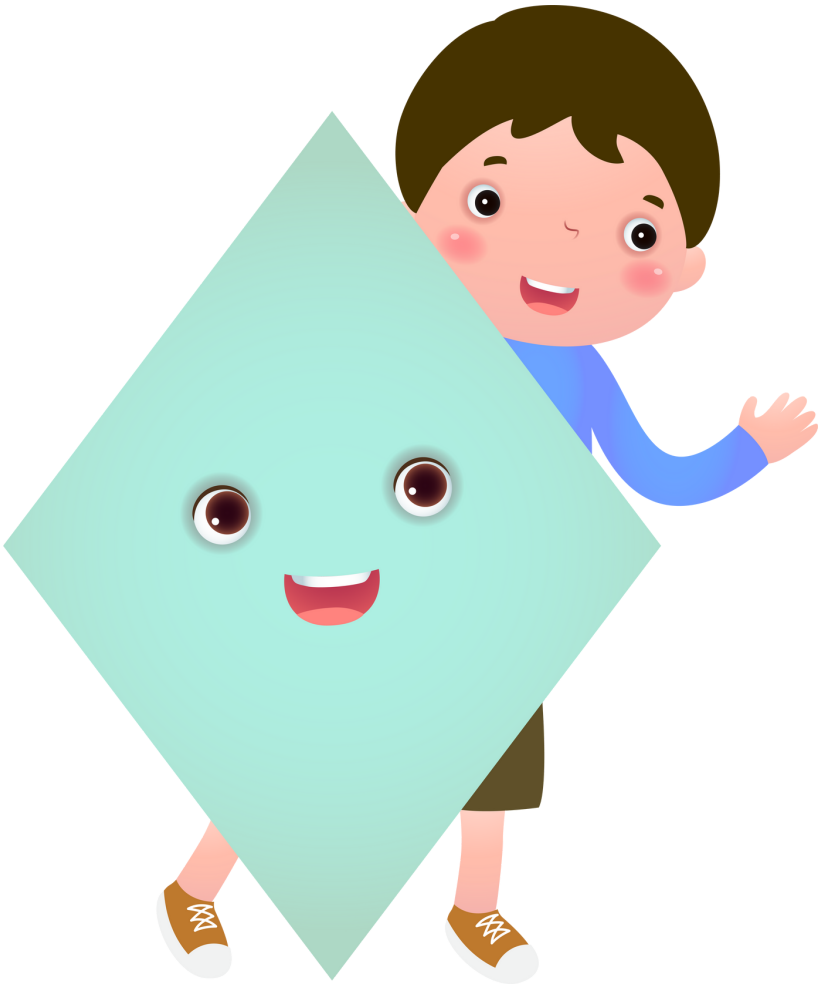

Circle the correct number of sides of each shapes.

4

5

2

# How Many Sides?

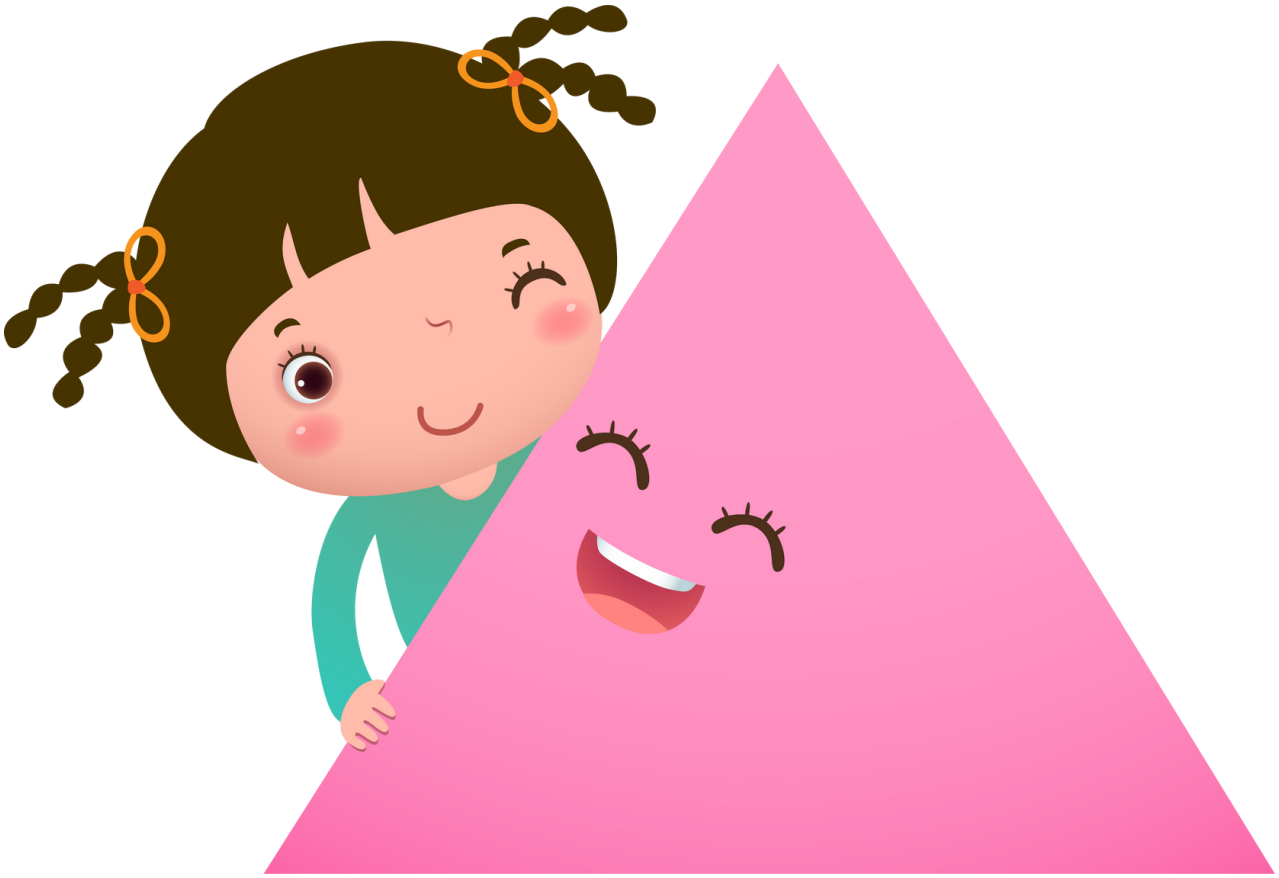

Circle the correct number of sides of each shapes.

4

3

2

# How Many Sides?

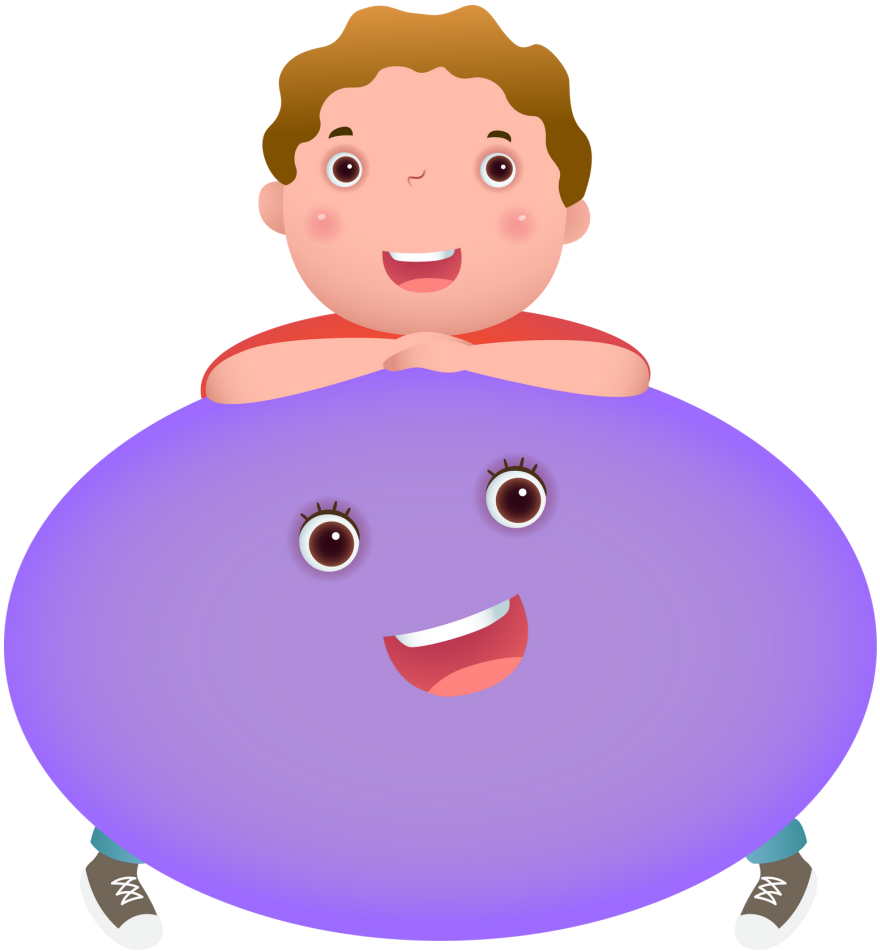

Circle the correct number of sides of each shapes.

0 1 2

# How Many Sides?

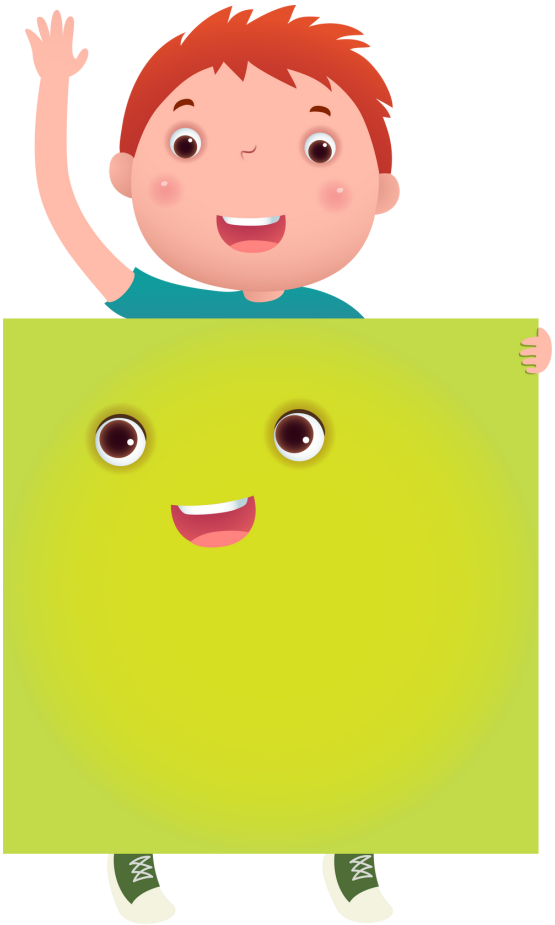

Circle the correct number of sides of each shapes.

4

3

6